TIME

A 1 DAY EQUALS 24 HOURS

A.1 FINDING DAY AND NIGHT

MCQ 1:

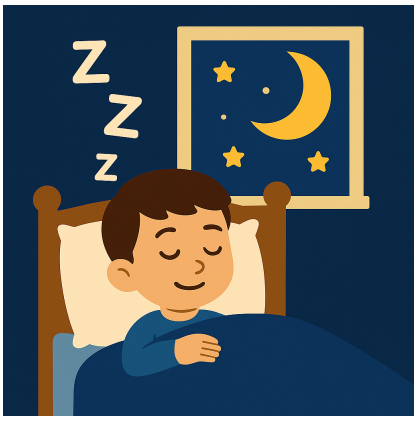

Check the part of the day for this picture:

- ☐ Day
- ☐ Night

MCQ 2:

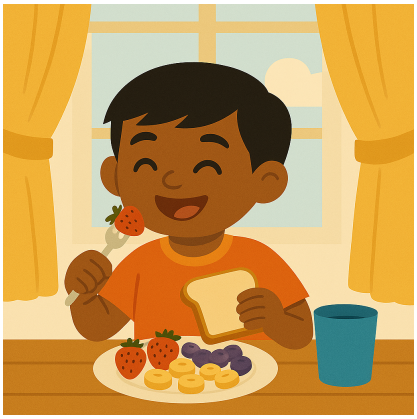

Check the part of the day for this picture:

- ☐ Day
- ☐ Night

MCQ 3:

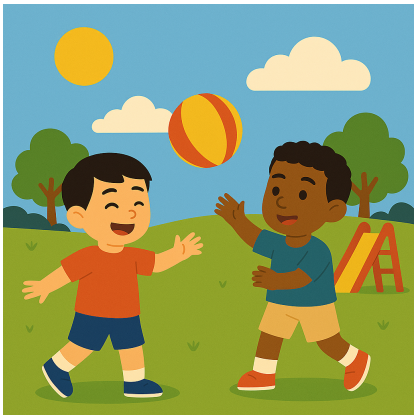

Check the part of the day for this picture:

- ☐ Day
- ☐ Night

MCQ 4:

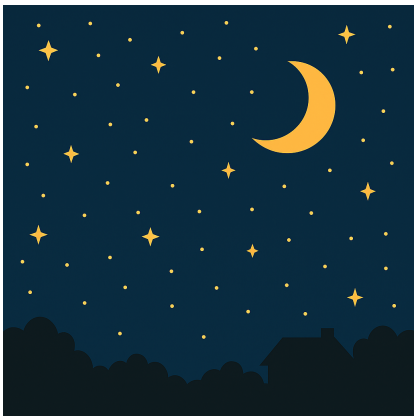

Check the part of the day for this picture:

- ☐ Morning
- ☐ Night

MCQ 5:

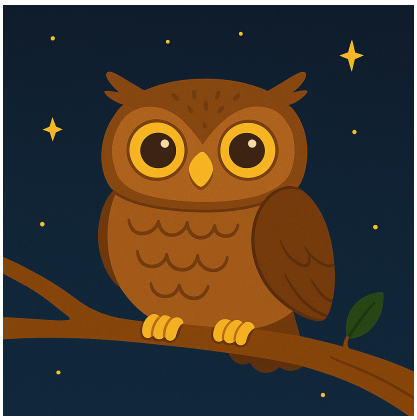

Check the part of the day for this picture:

- ☐ Day
- ☐ Night

MCQ 6:

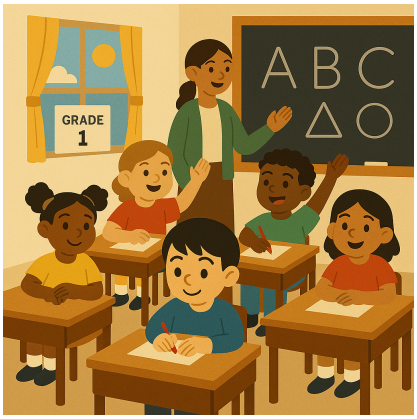

Check the part of the day for this picture:

- ☐ Day
- ☐ Night

B ORDER OF THE DAY

B.1 GUESSING THE TIME OF DAY

MCQ 7:

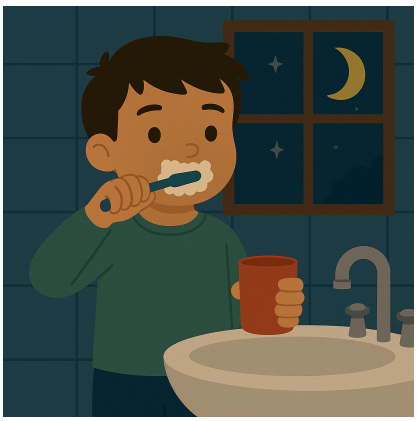

Check the part of the day shown in this picture:

- ☐ Morning
- ☐ Noon
- ☐ Afternoon
- ☐ Evening

MCQ 8:

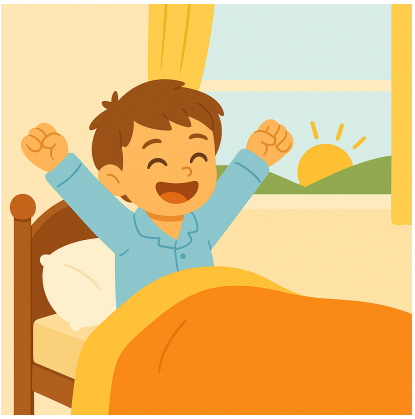

Check the part of the day shown in this picture:

- ☐ Morning
- ☐ Noon
- ☐ Afternoon
- ☐ Evening

MCQ 9:

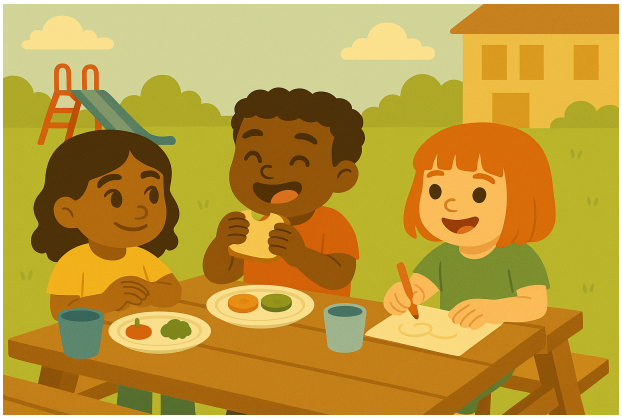

Check the part of the day shown in this picture:

- ☐ Morning
- ☐ Noon
- ☐ Afternoon
- ☐ Evening

MCQ 10:

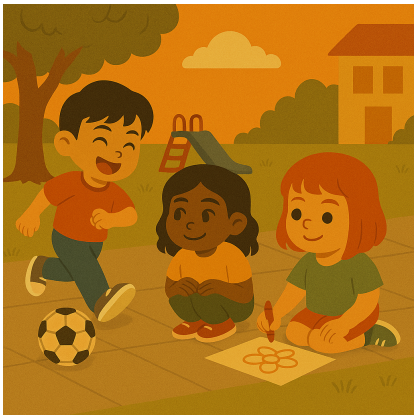

Check the part of the day shown in this picture:

- ☐ Morning
- ☐ Noon
- ☐ Afternoon
- ☐ Evening

C DAYS OF THE WEEK

C.1 DISCOVERING THE NEXT DAY

MCQ 11: What day comes after Tuesday?

- ☐ Monday
- ☐ Tuesday
- ☐ Wednesday
- ☐ Thursday
- ☐ Friday
- ☐ Saturday

☐ Sunday

MCQ 12: What day comes before Wednesday?

☐ Monday
☐ Tuesday
☐ Wednesday
☐ Thursday
☐ Friday
☐ Saturday
☐ Sunday

MCQ 13: What day comes after Friday?

☐ Monday
☐ Tuesday
☐ Wednesday
☐ Thursday
☐ Friday
☐ Saturday
☐ Sunday

MCQ 14: What day comes before Sunday?

☐ Monday
☐ Tuesday
☐ Wednesday
☐ Thursday
☐ Friday
☐ Saturday
☐ Sunday

MCQ 15: What day comes after Thursday?

☐ Monday
☐ Tuesday
☐ Wednesday
☐ Thursday
☐ Friday
☐ Saturday
☐ Sunday

MCQ 16: What day comes before Monday?

☐ Monday
☐ Tuesday
☐ Wednesday
☐ Thursday
☐ Friday
☐ Saturday
☐ Sunday

C.2 FIND THE SPECIAL DAYS

MCQ 17: What is the first day of the week?

☐ Monday
☐ Tuesday
☐ Wednesday
☐ Thursday
☐ Friday
☐ Saturday
☐ Sunday

MCQ 18: What is the last day of the week?

☐ Monday
☐ Tuesday
☐ Wednesday
☐ Thursday
☐ Friday
☐ Saturday
☐ Sunday

MCQ 19: What is the day between Friday and Sunday?

☐ Monday
☐ Tuesday
☐ Wednesday
☐ Thursday
☐ Friday
☐ Saturday
☐ Sunday

MCQ 20: My birthday is 5 October 2024, a Saturday. What is the day of my birthday?

☐ Monday
☐ Tuesday
☐ Wednesday
☐ Thursday
☐ Friday
☐ Saturday
☐ Sunday

C.3 COUNTING THE DAYS

Ex 21: How many days in a week?

☐ Days

Ex 22: The weekend is Saturday and Sunday. How many days in a weekend?

☐ Days

Ex 23: I have school from Monday until Friday. How many days?

☐ Days

Ex 24: I do not work Wednesday, Saturday, and Sunday. How many days do I work?

☐ Days

D MONTHS OF THE YEAR

D.1 DISCOVERING THE NEXT MONTH

MCQ 25: What month comes after April?

- ☐ January
- ☐ February
- ☐ March
- ☐ April
- ☐ May
- ☐ June
- ☐ July
- ☐ August
- ☐ September

MCQ 26: What month comes before July?

- ☐ January
- ☐ February
- ☐ March
- ☐ April
- ☐ May
- ☐ June
- ☐ July
- ☐ August
- ☐ September

MCQ 27: What month comes after August?

- ☐ January
- ☐ February
- ☐ March
- ☐ April
- ☐ May
- ☐ June
- ☐ July
- ☐ August
- ☐ September

MCQ 28: What month comes before March?

- ☐ January
- ☐ February
- ☐ March
- ☐ April
- ☐ May
- ☐ June
- ☐ July
- ☐ August
- ☐ September

MCQ 29: What month comes after December?

- ☐ January
- ☐ February
- ☐ March
- ☐ April
- ☐ May
- ☐ June
- ☐ July
- ☐ August
- ☐ September

MCQ 30: What month comes before October?

- ☐ April
- ☐ May
- ☐ June
- ☐ July
- ☐ August
- ☐ September
- ☐ October
- ☐ November
- ☐ December

D.2 FINDING THE SPECIAL MONTHS

MCQ 31: What is the last month of the year?

- ☐ April
- ☐ May
- ☐ June
- ☐ July
- ☐ August
- ☐ September
- ☐ October
- ☐ November
- ☐ December

MCQ 32: What is the month between April and June?

- ☐ April
- ☐ May
- ☐ June
- ☐ July
- ☐ August
- ☐ September
- ☐ October
- ☐ November
- ☐ December

MCQ 33: What is the month in which Mr. Tariel was born? Mr. Tariel was born 2 November 1981.

- ☐ April
- ☐ May
- ☐ June
- ☐ July
- ☐ August
- ☐ September
- ☐ October
- ☐ November
- ☐ December

MCQ 34: What is the first month of the year?

- ☐ January
- ☐ February
- ☐ March
- ☐ April
- ☐ May
- ☐ June
- ☐ July
- ☐ August
- ☐ September

D.3 COUNTING THE MONTHS

Ex 35: How many months in a year?

☐ Months

Ex 36: If you divide the year in two periods for seasons in the tropics (wet season and dry season), how many months per period?

☐ Months

Ex 37: If you divide the year in four periods for seasons (Spring, Summer, Fall, Winter), how many months per period?

☐ Months

Ex 38: I am the first day of October. How many months before the end of the year?

☐ Months

E DAYS IN A MONTH

E.1 READING CALENDARS

Ex 39: How many days are in March?

March 2025

Mon.	Tue.	Wed.	Thu.	Fri.	Sat.	Sun.
					1	2
3	4	5	6	7	8	9
10	11	12	13	14	15	16
17	18	19	20	21	22	23
24	25	26	27	28	29	30
31						

There are ☐ days.

MCQ 40: What day of the week is April 20th?

April 2025

Mon.	Tue.	Wed.	Thu.	Fri.	Sat.	Sun.
	1	2	3	4	5	6
7	8	9	10	11	12	13
14	15	16	17	18	19	20
21	22	23	24	25	26	27
28	29	30				

- ☐ Monday
- ☐ Tuesday
- ☐ Wednesday
- ☐ Thursday
- ☐ Friday
- ☐ Saturday
- ☐ Sunday

MCQ 41: What day of the week is my birthday, June 10th?

June 2025

Mon.	Tue.	Wed.	Thu.	Fri.	Sat.	Sun.
						1
2	3	4	5	6	7	8
9	10	11	12	13	14	15
16	17	18	19	20	21	22
23	24	25	26	27	28	29
30						

☐ Monday

☐ Tuesday

☐ Wednesday

☐ Thursday

☐ Friday

☐ Saturday

☐ Sunday

E.2 FINDING EVENTS IN CALENDAR

MCQ 42: What is the date of the Science Fair?

March 2025

Mon.	Tue.	Wed.	Thu.	Fri.	Sat.	Sun.
					1 Tennis Party	2
3	4 Mom's Birthday	5	6	7	8	9
10	11	12	13	14	15	16
17 Science Fair	18	19	20	21	22	23
24	25	26	27	28	29	30
31					Holidays	

☐ Saturday, March 1st

☐ Tuesday, March 4th

☐ Monday, March 10th

☐ Friday, March 14th

☐ Monday, March 17th

MCQ 43: What is the date of the Dentist?

April 2025

Mon.	Tue.	Wed.	Thu.	Fri.	Sat.	Sun.
	1	2	3 Game	4	5	6
7	8	9 Dentist	10	11	12	13
14	15	16	17	18	19	20
21	22	23	24	25	26	27
28	29 Zoo	30				

☐ Thursday, April 3rd

☐ Wednesday, April 9th

☐ Tuesday, April 15th

☐ Tuesday, April 29th

MCQ 44: What is the date of the Picnic?

May 2025

Mon.	Tue.	Wed.	Thu.	Fri.	Sat.	Sun.
			1 Exam	2	3	4
5	6	7	8	9	10	11
12	13	14	15	16 Picnic	17	18
19	20	21	22	23	24	25
26	27	28	29	30 Play	31	

☐ Thursday, May 1st

☐ Friday, May 16th

☐ Saturday, May 24th

☐ Friday, May 30th

MCQ 45: What is the date of the Concert?

June 2025

Mon.	Tue.	Wed.	Thu.	Fri.	Sat.	Sun.
						1
2	3	4	5	6	7 Concert	8
9	10	11	12	13	14	15
16	17 Swim	18	19	20	21	22
23	24	25	26	27	28	29
30						

☐ Sunday, June 1st

☐ Tuesday, June 3th

☐ Saturday, June 7th

☐ Monday, June 30th

F READING CLOCK FOR HALF-HOUR INTERVALS

F.1 READING CLOCK

Ex 46:

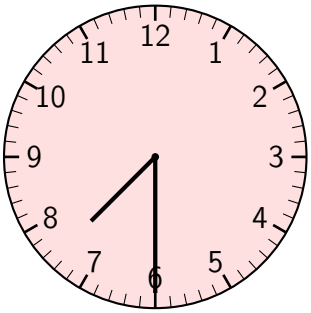

Morning

What time does this clock show?

It's ☐:☐ in the morning.

Ex 47:

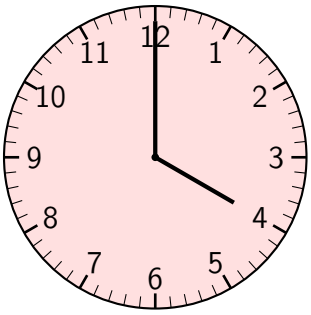

Afternoon

What time does this clock show?

It's ☐:☐ in the afternoon.

Ex 48:

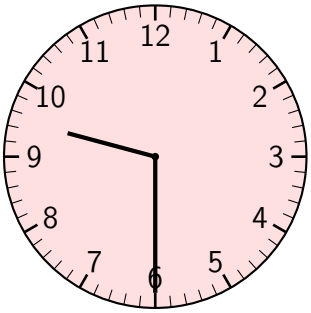

Night

What time does this clock show?

It's ☐:☐ at night.

Ex 49:

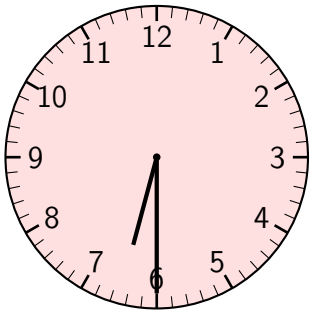

Evening

What time does this clock show?

It's ☐:☐ in the evening.

Ex 50:

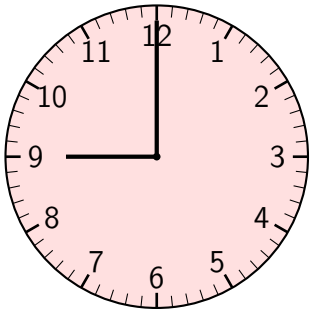

Morning

What time does this clock show?

It's ☐:☐ in the morning.