DATA

A PICTOGRAPH

A.1 REPRESENTING DATA

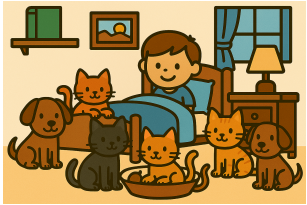

MCQ 1: Some animals in the bedroom:

Choose the correct answer:

☐

3		
2		
1		
	Cat	Dog

☐

3		
2		
1		
	Chat	Chien

☐

4		
3		
2		
1		
	Chat	Chien

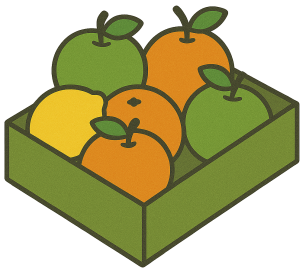

MCQ 2: In the fruits in the box:

Choose the correct answer:

☐

2			
1			
	Lemon	Orange	Apple

☐

3			
2			
1			
	Lemon	Orange	Apple

☐

3			
2			
1			
	Lemon	Orange	Apple

MCQ 3: In the vegetables in the box:

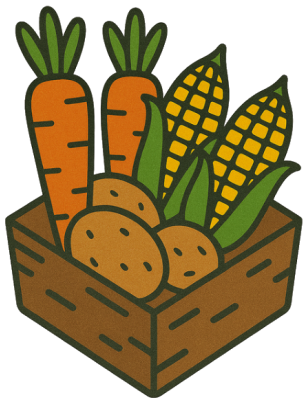

Choose the correct answer:

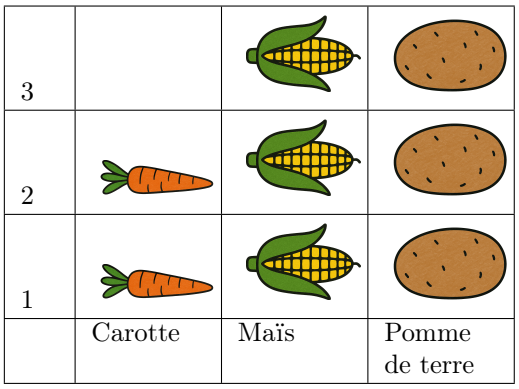

☐

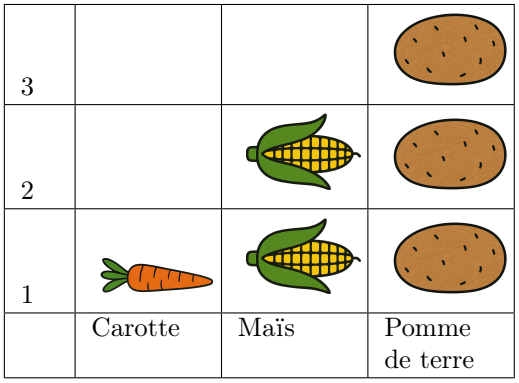

☐

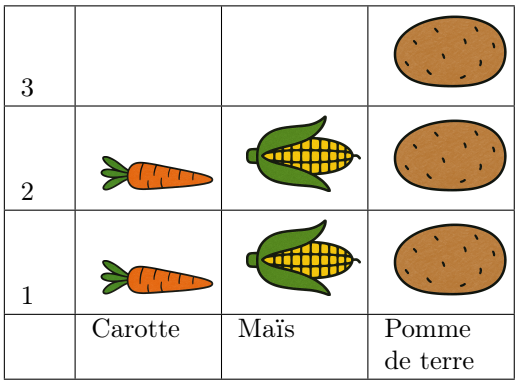

☐

A.2 INTERPRETING PICTOGRAPHS

Ex 4:

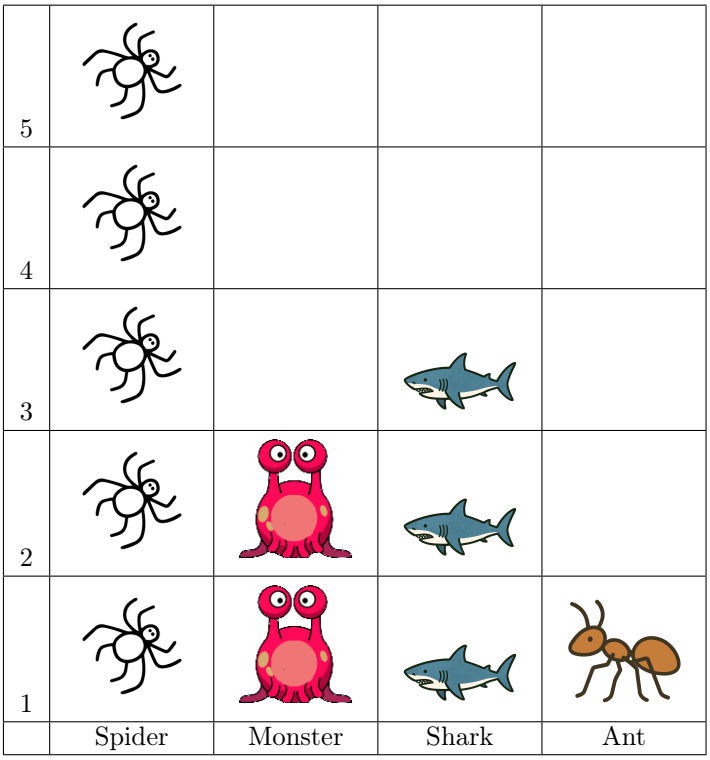

In his class, Hugo asks the students: "What do you fear the most?"
He represents the result with a pictograph

How many students select shark as the most feared?

☐ students

Which is the most feared?

☐ Spider
☐ Monster
☐ Shark

Which is the least feared?

☐ Spider
☐ Ant
☐ Shark

Ex 5:

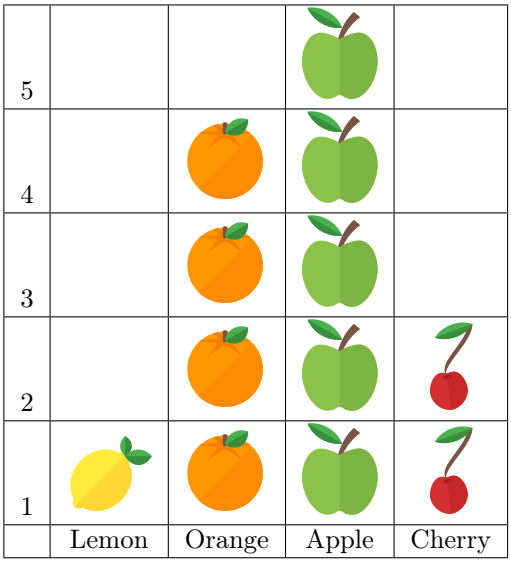

In his class, Hugo asks the students: "What is your favorite fruit?"
He represents the result with a pictograph

How many students select orange as favorite fruit?

☐ students

Which fruit is the most popular?

☐ Lemon
☐ Orange
☐ Apple

Which fruit is the least popular?

☐ Lemon
☐ Orange
☐ Apple

Ex 6: In his class, Hugo asks the students: "What is your favorite food?"
He represents the result with a pictograph

5				
4				
3				
2				
1				
	Carrot	Cucumber	Corn	Potato

How many students select corn as favorite food?

☐ students

Which food is the most popular?

☐ Carrot
☐ Cucumber
☐ Corn

Which food is the least popular?

☐ Carrot
☐ Potato
☐ Corn