ORDERING NUMBERS

A DEFINITIONS

A.1 COMPARING NUMBERS OF CUBES

Ex 1:

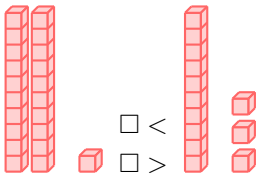

□ <
□ >
□ =

Ex 2:

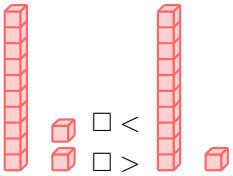

□ <
□ >
□ =

Ex 3:

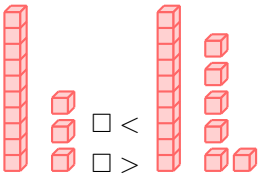

□ <
□ >
□ =

Ex 4:

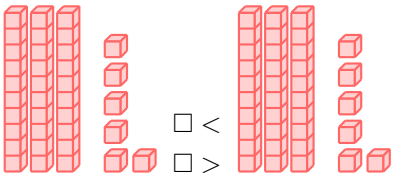

□ <
□ >
□ =

Ex 5:

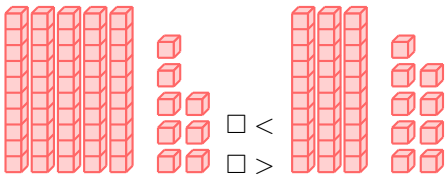

□ <
□ >
□ =

Ex 6:

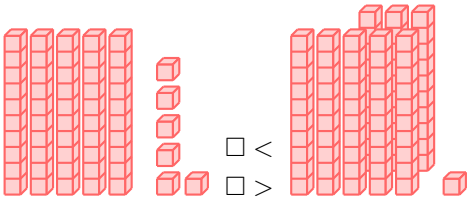

□ <
□ >
□ =

A.2 COMPARING NUMBERS OF CIRCLES

Ex 7:

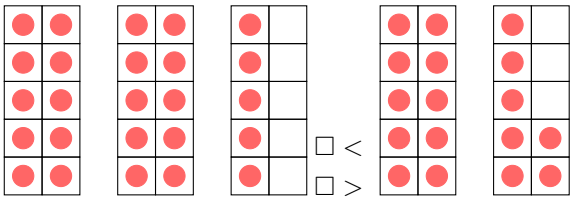

□ <
□ >
□ =

Ex 8:

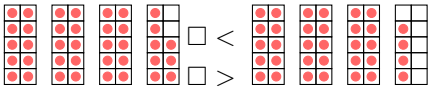

□ <
□ >
□ =

Ex 9:

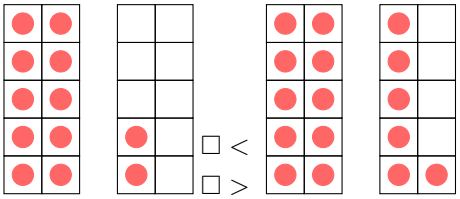

□ <
□ >
□ =

Ex 10:

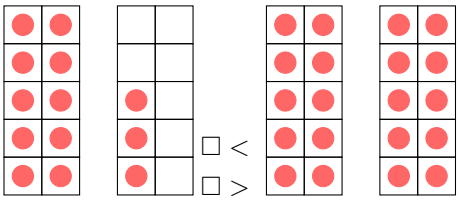

□ <
□ >
□ =

B HOW TO COMPARE 2-DIGIT NUMBERS

B.1 COMPARING NUMBERS

Ex 11:

□ <
21 □ > 13
□ =

Ex 12:

□ <
36 □ > 52
□ =

Ex 13:

□ <
88 □ > 26
□ =

Ex 14:

$$5 \ \square \ 22$$

☐ >
☐ <
☐ =

Ex 15:

$$68 \ \square \ 62$$

☐ <
☐ >
☐ =

Ex 16:

$$90 \ \square \ 61$$

☐ <
☐ >
☐ =

Ex 17:

$$43 \ \square \ 48$$

☐ <
☐ >
☐ =

Ex 18:

$$35 \ \square \ 35$$

☐ <
☐ >
☐ =

B.2 ORDERING NUMBERS

MCQ 19: Order the following numbers from least to greatest:

$$10, 6, 18, 22$$

Choose one answer:

- ☐ $6 < 18 < 10 < 22$
- ☐ $6 < 10 < 22 < 18$
- ☐ $10 < 18 < 6 < 22$
- ☐ $6 < 10 < 18 < 22$

MCQ 20: Order the following numbers from least to greatest:

$$12, 5, 25, 17$$

Choose one answer:

- ☐ $5 < 12 < 17 < 25$
- ☐ $12 < 5 < 25 < 17$
- ☐ $5 < 25 < 12 < 17$
- ☐ $12 < 17 < 5 < 25$

MCQ 21: Order the following numbers from least to greatest:

$$15, 8, 21, 13$$

Choose one answer:

- ☐ $15 < 8 < 21 < 13$
- ☐ $8 < 21 < 15 < 13$
- ☐ $8 < 13 < 15 < 21$
- ☐ $15 < 13 < 8 < 21$

MCQ 22: Order the following numbers from least to greatest:

$$22, 16, 30, 19$$

Choose one answer:

- ☐ $22 < 16 < 30 < 19$
- ☐ $16 < 19 < 22 < 30$
- ☐ $16 < 30 < 22 < 19$
- ☐ $22 < 19 < 16 < 30$

B.3 COMPARING NUMBERS IN REAL-WORLD PROBLEMS

MCQ 23: On Monday, Lily planted 28 flowers in the garden.
On Tuesday, she planted 34 more flowers.
Which day did Lily plant more flowers?

- ☐ Monday
- ☐ Tuesday
- ☐ Lily planted the same number of flowers on both days.

MCQ 24: On Wednesday, Farmer Joe picked up 45 eggs.
On Thursday, Farmer Joe picked up 39 eggs.
Which day did Farmer Joe pick up more eggs?

- ☐ Wednesday
- ☐ Thursday
- ☐ Farmer Joe picked up the same number of eggs on both days.

MCQ 25: Su has 27 marbles.
Aisha has 32 marbles.
Who has more marbles?

- ☐ Su
- ☐ Aisha
- ☐ They have the same number of marbles.

MCQ 26: Hugo has 53 Pokémon cards.
Louis has 47 Pokémon cards.
Who has more Pokémon cards?

- ☐ Hugo
- ☐ Louis
- ☐ They have the same number of Pokémon cards.

MCQ 27: Maya has 73 colorful stickers.
Leo has 67 colorful stickers.
Who has more stickers?

- ☐ Maya
- ☐ Leo
- ☐ They have the same number of stickers.