LENGTHS

A COMPARING LENGTHS

A.1 COMPARING CHILDREN'S HEIGHTS

Ex 1:

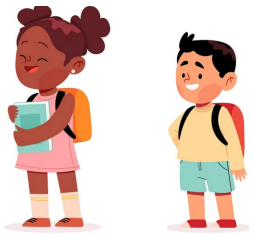

The girl is **taller than** the boy.

Answer: The girl is taller than the boy.

Ex 2:

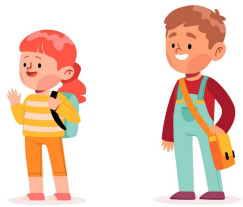

The girl is **shorter than** the boy.

Answer: The girl is shorter than the boy.

Ex 3:

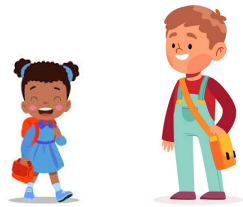

The girl is **shorter than** the boy.

Answer: The girl is shorter than the boy.

Ex 4:

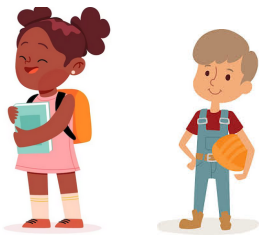

The girl is **taller than** the boy.

Answer: The girl is taller than the boy.

A.2 COMPARING BLOCK'S HEIGHTS

Ex 5:

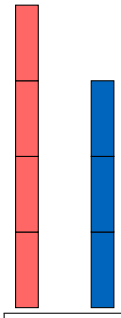

4 blocks are **taller than** 3 blocks.

Answer: 4 blocks are taller than 3 blocks.

Ex 6:

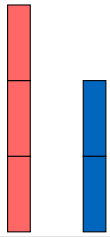

3 blocks are **taller than** 2 blocks.

Answer: 3 blocks are taller than 2 blocks.

Ex 7:

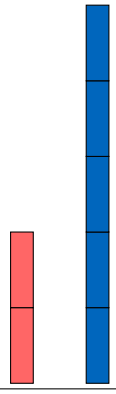

2 blocks are **shorter than** 5 blocks.

Answer: 2 blocks are shorter than 5 blocks.

Ex 8:

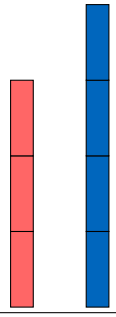

3 blocks are **shorter than** 4 blocks.

Answer: 3 blocks are shorter than 4 blocks.

B MEASURING LENGTHS

B.1 MEASURING LENGTHS WITH BLOCKS

Ex 9:

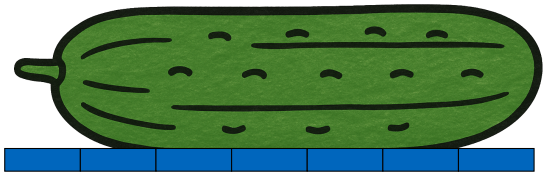

How long?

$\boxed{7}$ blocks long

Answer: The cucumber measures 7 blocks long.

Ex 10:

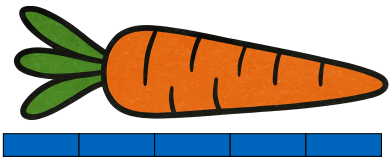

How long?

$\boxed{5}$ blocks long

Answer: The carrot measures 5 blocks long.

Ex 11:

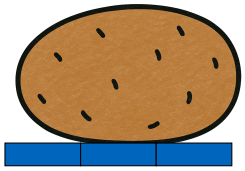

How long?

$\boxed{3}$ blocks long

Answer: The potato measures 3 blocks long.

Ex 12:

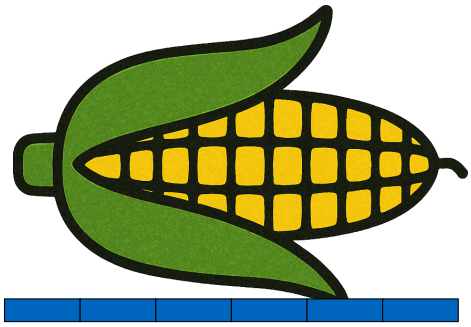

How long?

$\boxed{6}$ blocks long

Answer: The corn measures 6 blocks long.

B.2 MEASURING LENGTHS WITH ERASERS

Ex 13:

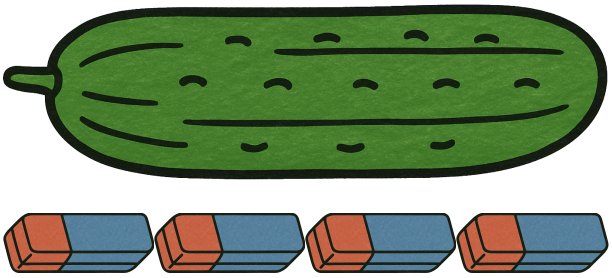

How long?

$\boxed{4}$ erasers long

Answer: The cucumber measures 4 erasers long.

Ex 14:

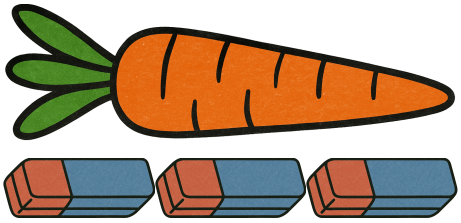

How long?

$\boxed{3}$ erasers long

Answer: The carrot measures 3 erasers long.

Ex 15:

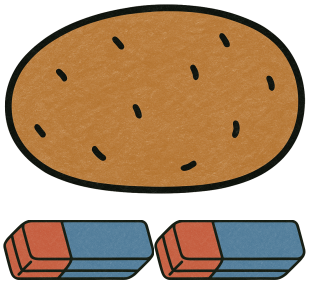

How long?

$\boxed{2}$ erasers long

Answer: The potato measures 2 erasers long.

Ex 16:

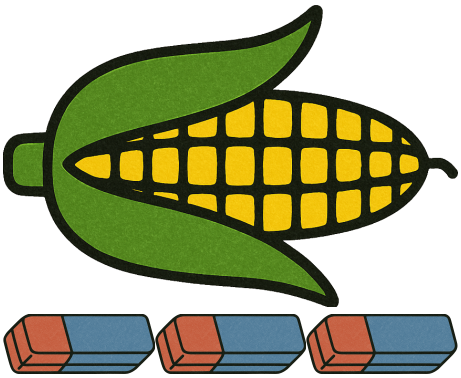

How long?

$\boxed{3}$ erasers long

Answer: The corn measures 3 erasers long.

C UNITS OF LENGTH

C.1 CHOOSING THE UNIT OF LENGTH

MCQ 17: Which unit will be used to measure how tall a house is?

Choose 1 answer:

☐ Centimeters

☒ Meters

Answer: Meters will be used to measure how tall a house is.

MCQ 18: Which unit will be used to measure how long a pencil is?

Choose 1 answer:

☒ Centimeters

☐ Meters

Answer: Centimeters will be used to measure how long a pencil is.

MCQ 19: Which unit will be used to measure how tall a tree is?

Choose 1 answer:

☐ Centimeters

☒ Meters

Answer: Meters will be used to measure how tall a tree is.

MCQ 20: Which unit will be used to measure how long a book is?

Choose 1 answer:

☒ Centimeters

☐ Meters

Answer: Centimeters will be used to measure how long a book is.

C.2 MEASURING

Ex 21:

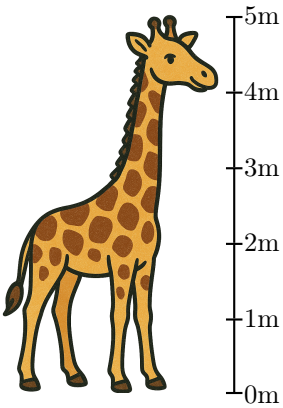

The giraffe measures 5 **meters** tall.

Answer: The giraffe measures 5 meters tall.

Ex 22:

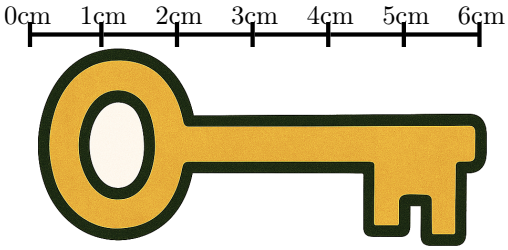

The key measures 6 **centimeters** long.

Answer: The key measures 6 centimeters long.

Ex 23:

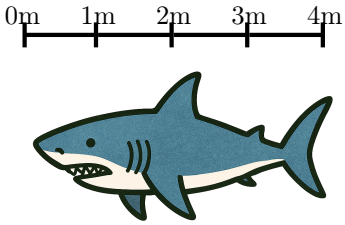

The shark measures 4 **meters** long.

Answer: The shark measures 4 meters long.

Ex 24:

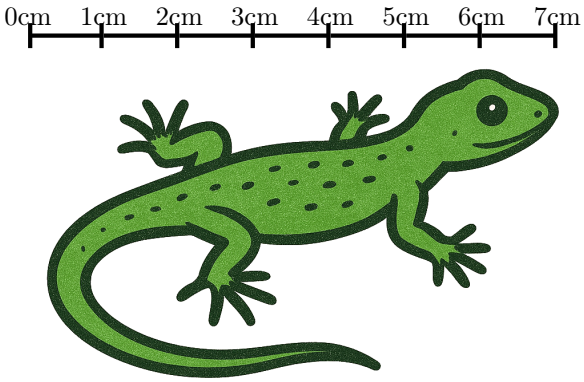

The lizard measures 7 **centimeters** long.

Answer: The lizard measures 7 centimeters long.