AXIAL SYMMETRY

A AXIAL SYMMETRY

A.1 DRAWING THE AXIS OF SYMMETRY

Ex 1:

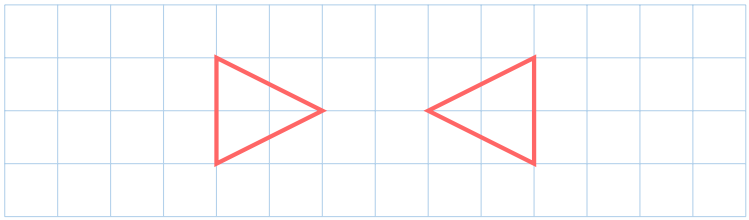

Draw the axis of symmetry.

Ex 2:

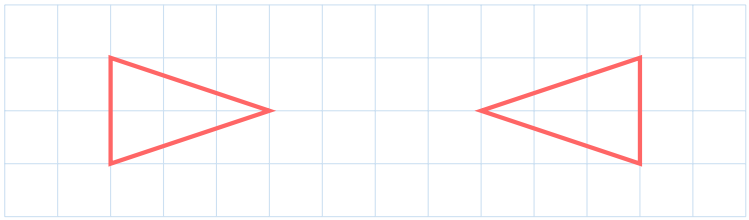

Draw the axis of symmetry.

Ex 3:

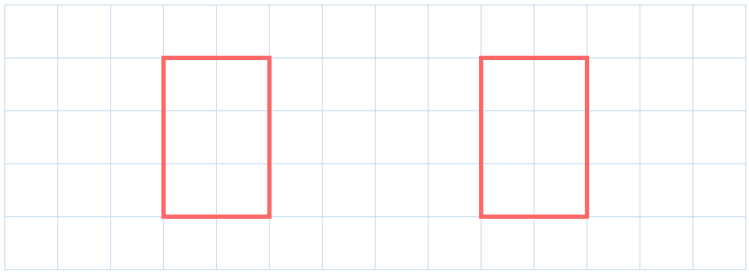

Draw the axis of symmetry.

Ex 4:

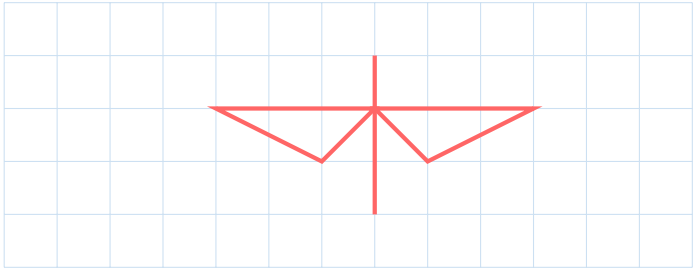

Draw the axis of symmetry.

Bird

A.2 DRAWING THE AXIS OF SYMMETRY

Ex 5:

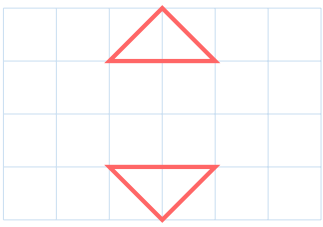

Draw the axis of symmetry.

Ex 6:

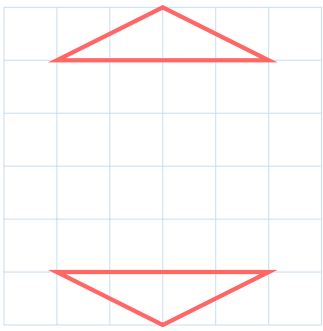

Draw the axis of symmetry.

Ex 7:

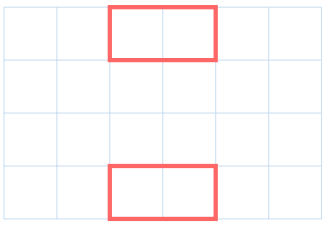

Draw the axis of symmetry.

B DRAWING THE MIRROR OF A FIGURE

B.1 DRAWING MIRROR FIGURES

Ex 8:

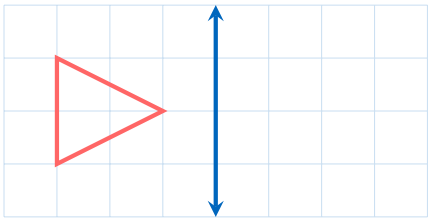

Draw the mirror figure.

axis of symmetry

Ex 9:

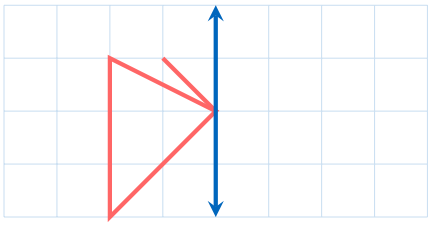

Draw the mirror figure.

axis of symmetry

Ex 10:

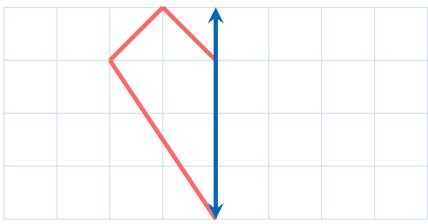

Draw the mirror figure.

axis of symmetry

Ex 11:

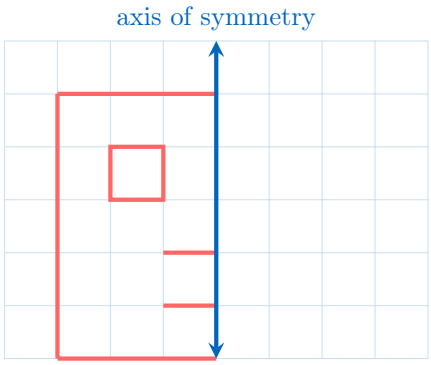

Draw the mirror figure.

axis of symmetry