A THREE-DIMENSIONAL SHAPES

A.1 IDENTIFYING FLAT OR SOLID SHAPES

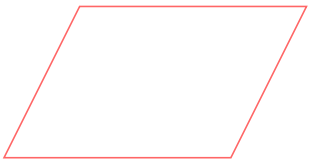

MCQ 1: Is this shape flat or solid?

Pick the right answer:

☒ 2D shape

☐ 3D shape

Answer: It is a 2D shape because it's flat, with only length and width.

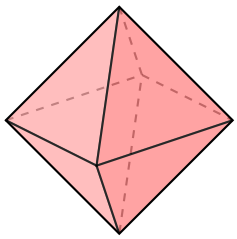

MCQ 2: Is this shape flat or solid?

Pick the right answer:

☐ 2D shape

☒ 3D shape

Answer: It is a 3D shape because it's solid, with length, width, and depth.

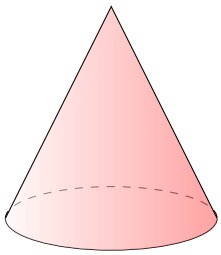

MCQ 3: Is this shape flat or solid?

Pick the right answer:

☐ 2D shape

☒ 3D shape

Answer: It is a 3D shape because it's solid, with length, width, and depth.

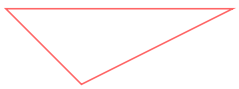

MCQ 4: Is this shape flat or solid?

Pick the right answer:

☒ 2D shape

☐ 3D shape

Answer: It is a 2D shape because it's flat, with only length and width.

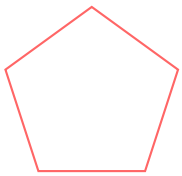

MCQ 5: Is this shape flat or solid?

Pick the right answer:

☒ 2D shape

☐ 3D shape

Answer: It is a 2D shape because it's flat, with only length and width.

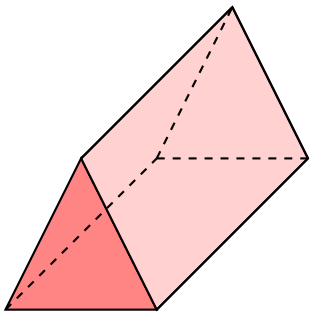

MCQ 6: Is this shape flat or solid?

Pick the right answer:

☐ 2D shape

☒ 3D shape

Answer: It is a 3D shape because it's solid, with length, width, and depth.

A.2 COUNTING FACES

Ex 7:

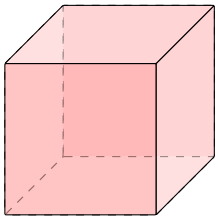

How many faces does this cube have?

$\boxed{6}$ faces

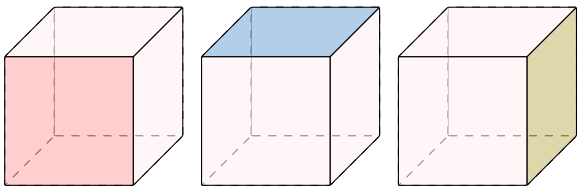

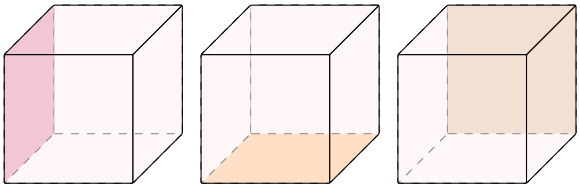

Answer: Count each flat surface to find the number of faces.

There 6 faces.

Ex 8:

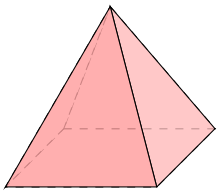

How many faces does this square Pyramid have?

$\boxed{5}$ faces

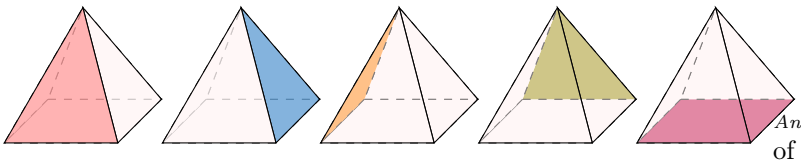

Answer: Count each flat surface to find the number of faces

There are **5 faces**.

Ex 9:

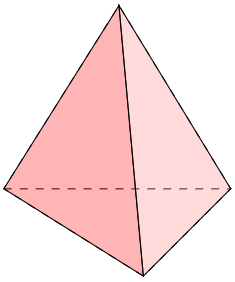

How many faces does this triangular pyramid have?

$\boxed{4}$ faces

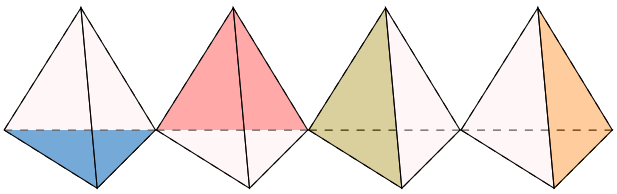

Answer: Count each flat surface to find the number of faces.

There are **4 faces**.

Ex 10:

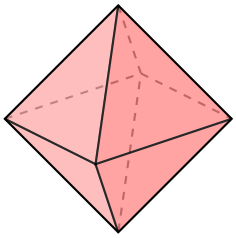

How many faces does this eight-faced die have?

$\boxed{8}$ faces

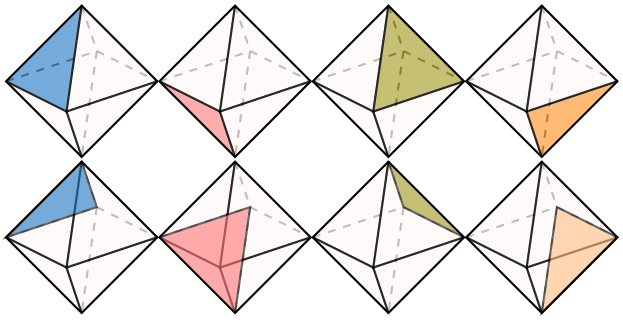

Answer: Count each flat surface to find the number of faces.

There are **8 faces**.

A.3 COUNTING EDGES

Ex 11:

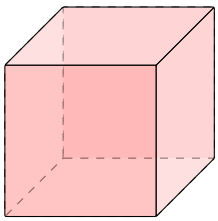

How many edges does this cube have?

$\boxed{12}$ edges

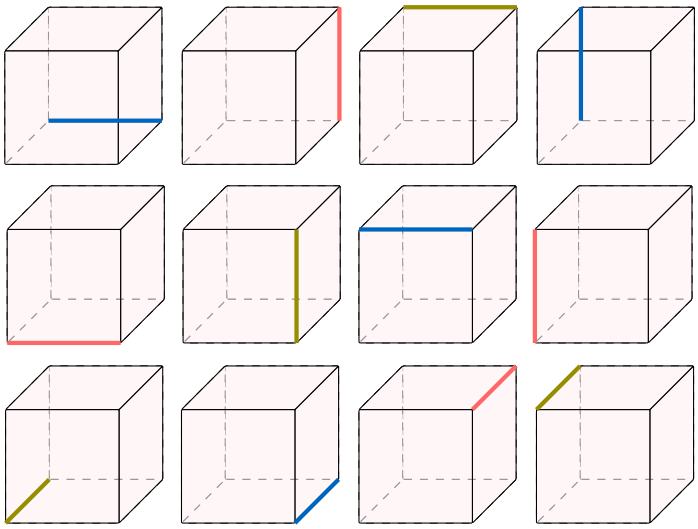

Answer: Count each line where two faces meet to find the number of edges.

There are **12 edges**.

Ex 12:

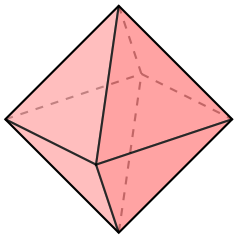

How many edges does this eight-faced die have?

$\boxed{12}$ edges

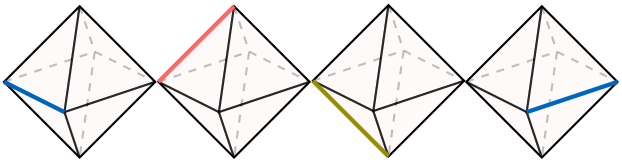

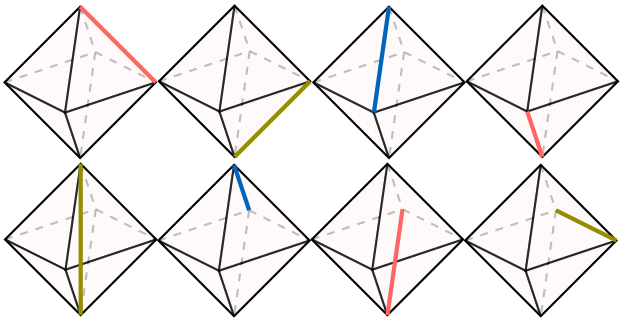

Answer: Count each line where two faces meet to find the number of edges.

There are **12 edges**.

Ex 13:

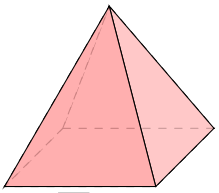

How many edges does this square Pyramid have?

5 edges

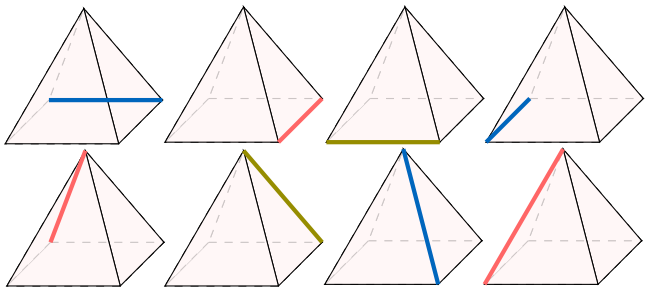

Answer: Count each line where two faces meet to find the number of edges.

There are **8 edges**.

A.4 COUNTING VERTICES

Ex 14:

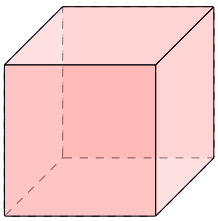

How many vertices does this cube have?

8 vertices

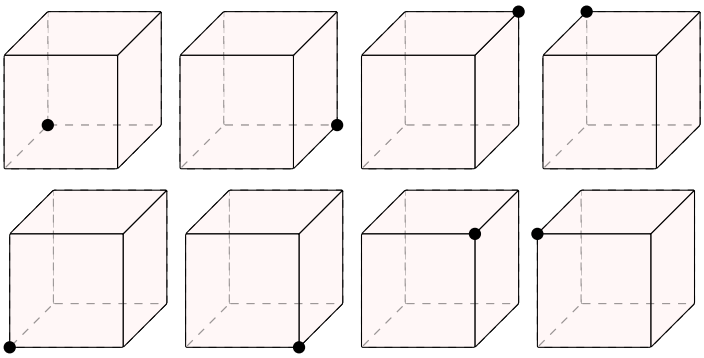

Answer: Count each corner where the lines meet to find the number of vertices.

There are **8 vertices**.

Ex 15:

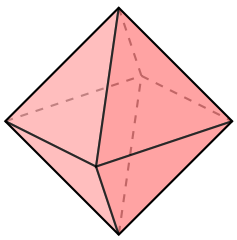

How many vertices does this eight-faced die have?

6 vertices

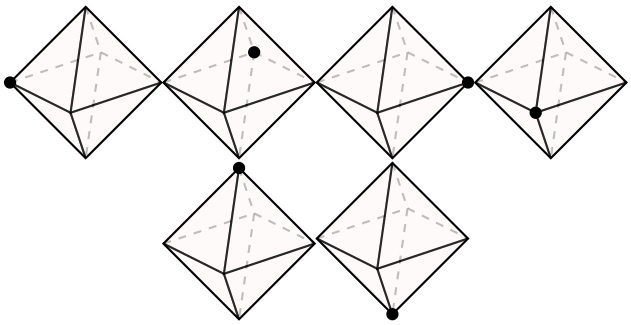

Answer: Count each corner where the lines meet to find the number of vertices.

There are **6 vertices**.

Ex 16:

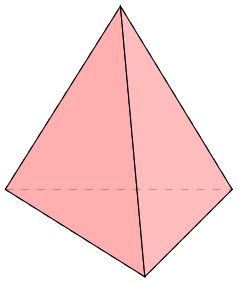

How many vertices does this triangular pyramid have?

4 vertices

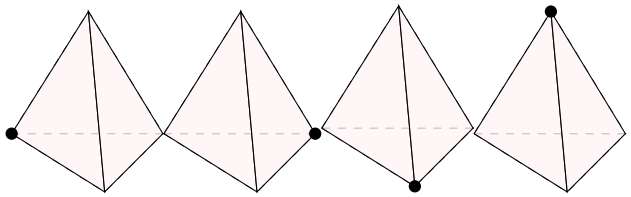

Answer: Count each corner where the lines meet to find the number of vertices.

There are **4 vertices**.

B DRAWING THREE-DIMENSIONAL SHAPES

B.1 COUNTING VISIBLE AND HIDDEN EDGES

Ex 17:

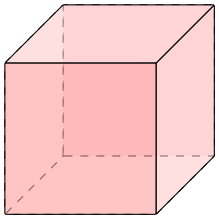

Count the number of visible and hidden edges on this cube

$\boxed{9}$ visible edges
$\boxed{3}$ hidden edges

Answer:

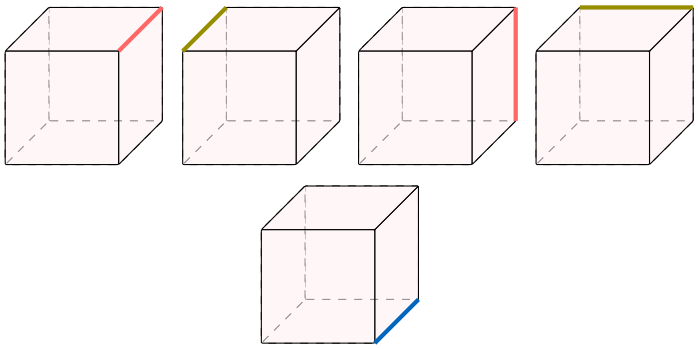

- 9 visible edges:

- 3 hidden edges:

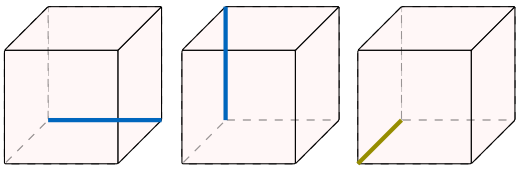

Ex 18:

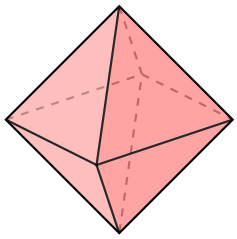

Count the number of visible and hidden edges on this eight-faced die.

$\boxed{8}$ visible edges
$\boxed{4}$ hidden edges

Answer:

- 8 visible edges

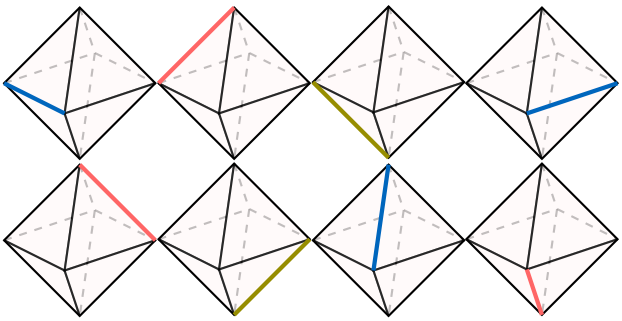

- 4 hidden edges

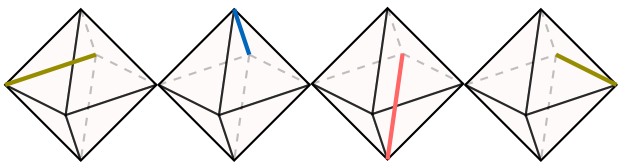

Ex 19:

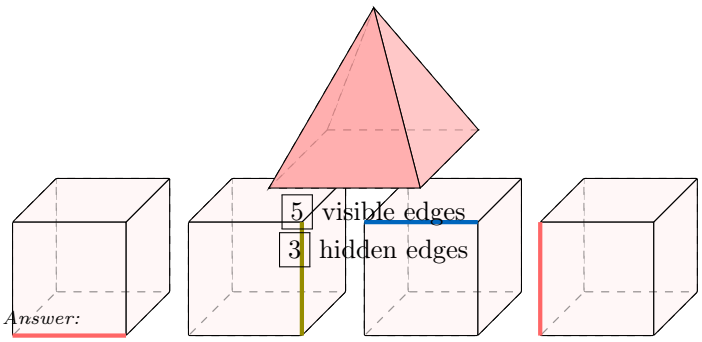

Count the number of visible and hidden edges on this square Pyramid.

$\boxed{5}$ visible edges
$\boxed{3}$ hidden edges

Answer:

- 5 visible edges

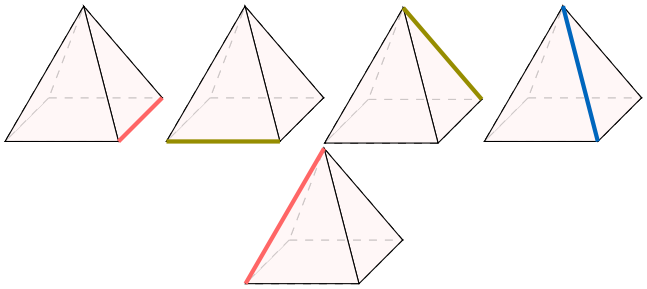

- 3 hidden edges

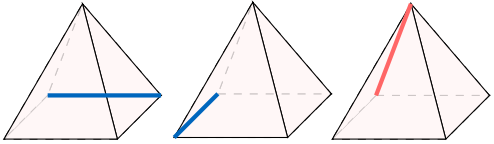

B.2 DRAWING THREE-DIMENSIONAL SHAPES

Ex 20:

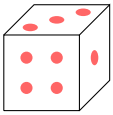

Draw this cube on your graph paper.

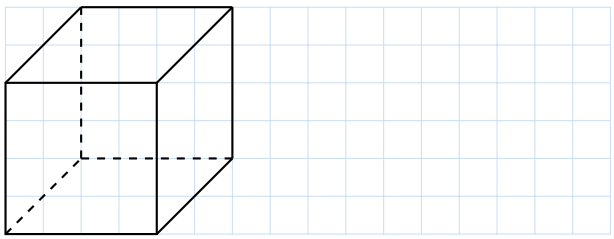

Answer:

1.

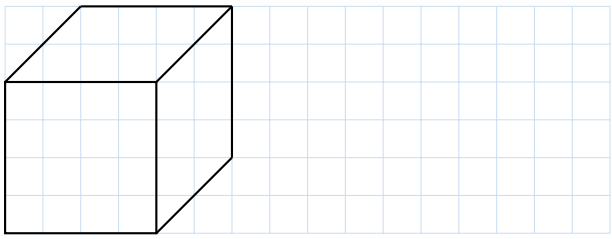

Draw the visible edges with solid lines:

2.

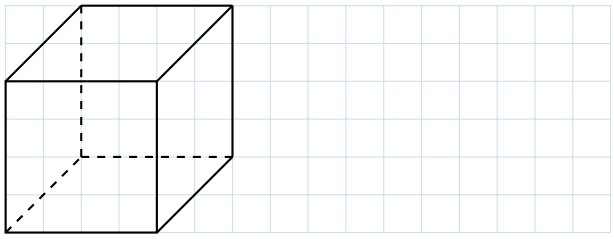

Draw the hidden edges with dotted lines:

Ex 21:

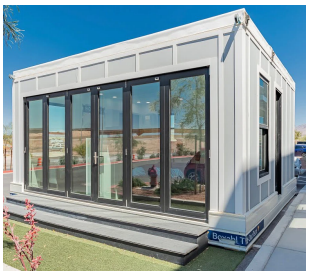

Draw this cube on your graph paper.

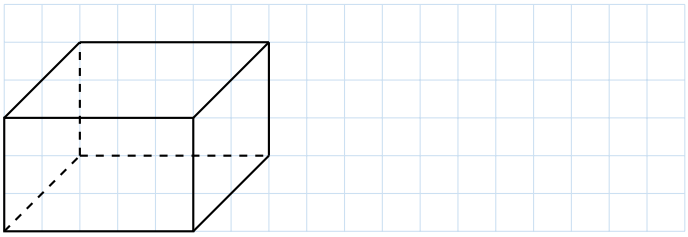

Answer:

1.

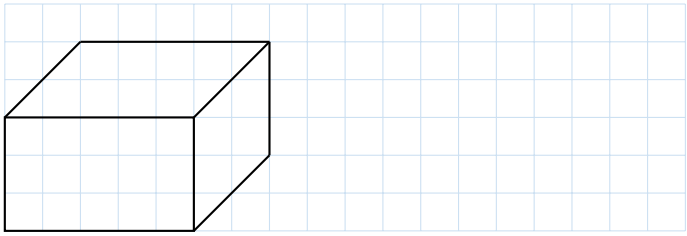

Draw the visible edges with solid lines:

2.

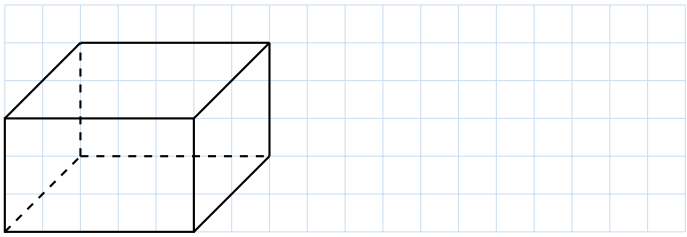

Draw the hidden edges with dotted lines:

Ex 22:

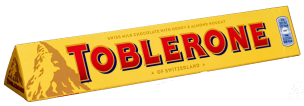

Draw this triangular prism on your graph paper.

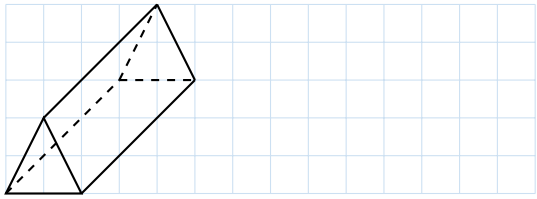

Answer:

1.

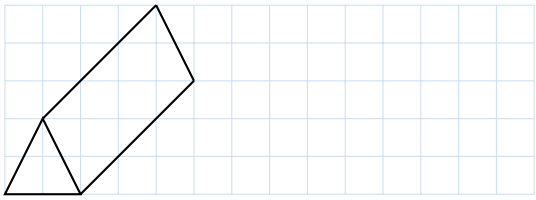

Draw the visible edges with solid lines:

2.

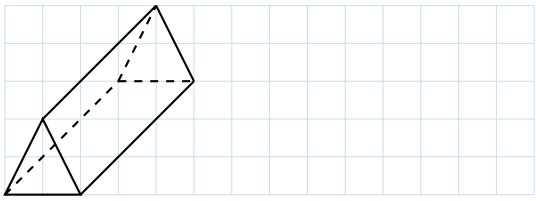

Draw the hidden edges with dotted lines:

Ex 23:

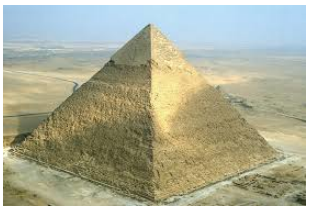

Draw this pyramid on your graph paper.

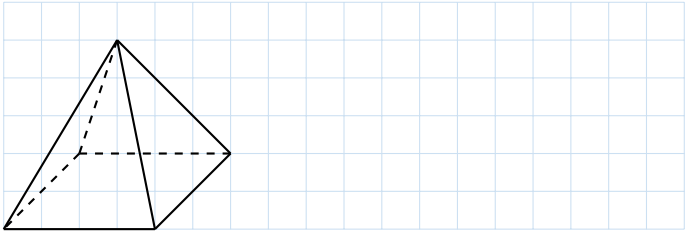

Answer:

1.

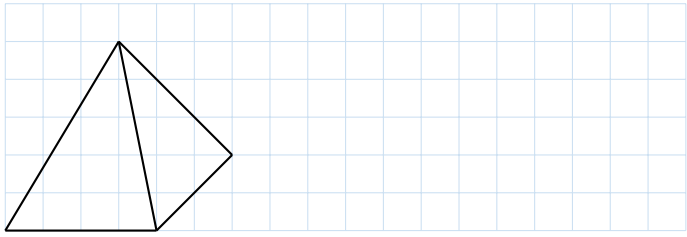

Draw the visible edges with solid lines:

2.

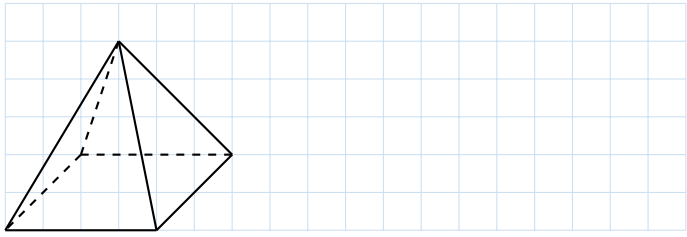

Draw the hidden edges with dotted lines:

C CLASSIFICATION

C.1 FINDING THE SHAPES

Ex 24:

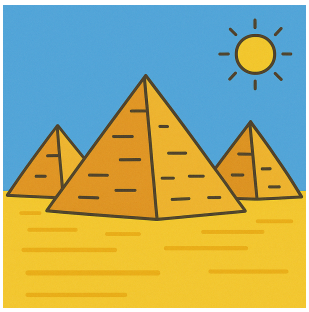

Can you find all the pyramids in the picture?

$\boxed{3}$ pyramids

Answer: The picture shows 3 pyramids.

Ex 25:

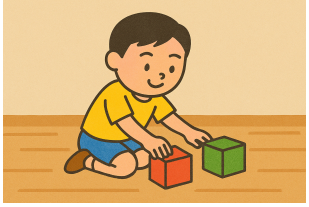

Can you find all the cubes in the picture?

$\boxed{2}$ cubes

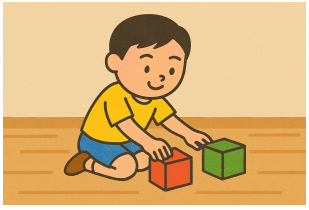

Answer: A cube is a 3D shape with six equal square faces. Count each cube in the picture. The picture shows boys playing with two cubes. There are **2 cubes**.

Ex 26:

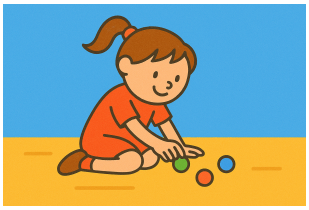

Can you find all the spheres in the picture?

$\boxed{3}$ spheres

Answer: A sphere is a round 3D shape, like a marble. Count each sphere in the picture. The picture shows a girl playing with 3 marbles, which are 3 spheres. There are **3 spheres**.